Name _____ Date _____

Science Ms. Hanna

Find the area and volume hw

Directions: *Below are 6 rectangles/squares find the area of the boxes using your ruler. Show all work (even the formula)*

1)

2)

3)

4)

5)

6)

Directions: *Below are 4 rectangles/squares find the volume of the boxes using your ruler. Show all work (even the formula)*

7)

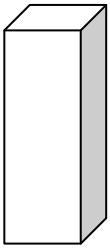

8)

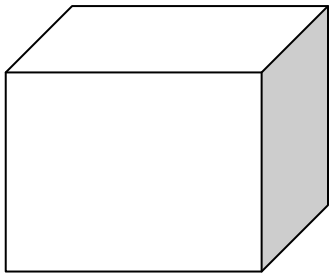

9)

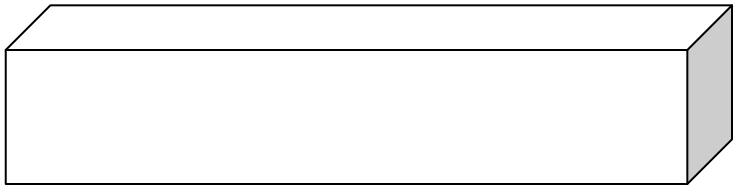

10)

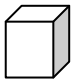